Worksheets

I. Correct the shapes of boxes drawn in the following flowchart for the given problem.

Draw a flowchart to accept four numbers. Find and print their sum and average.

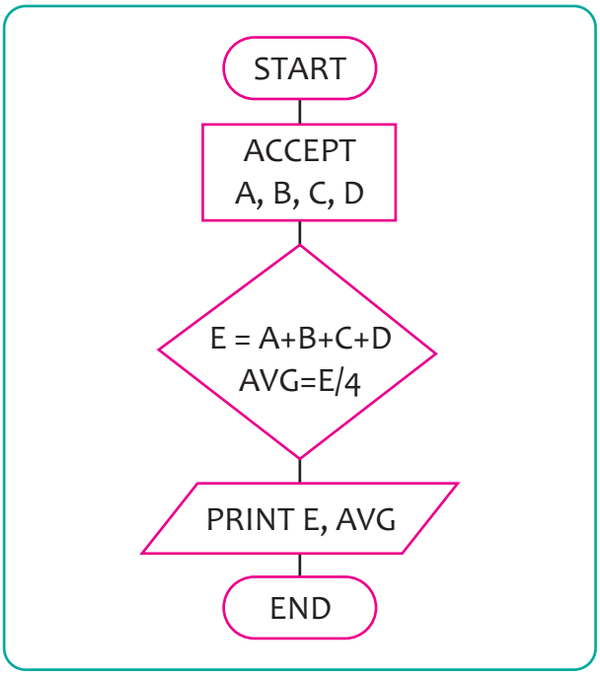

Wrong

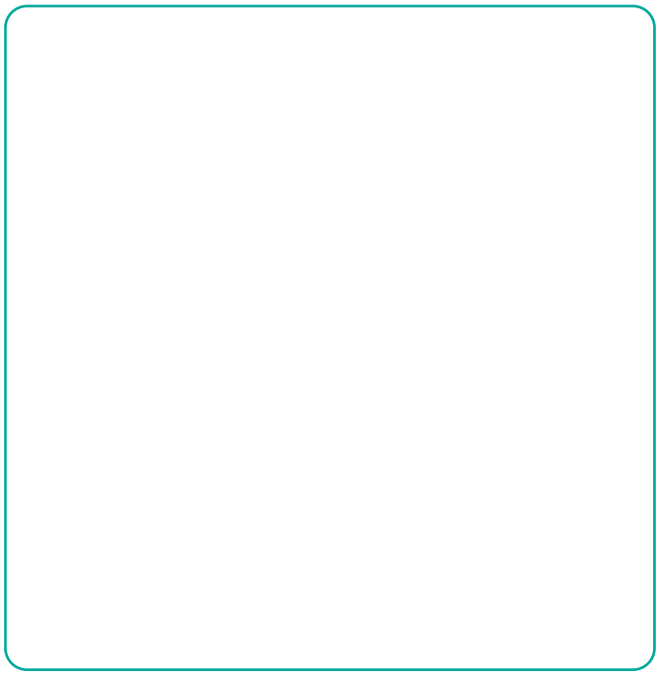

Correct

II. Fill in the missing terms int he following examples of flowcharts.

a.

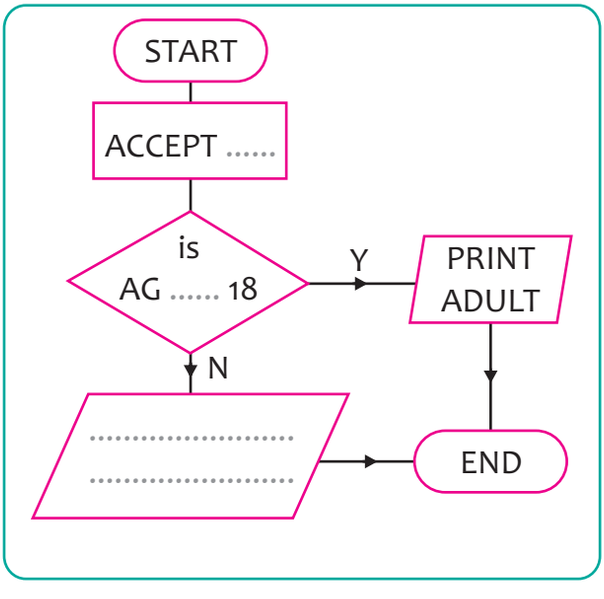

ACCEPT age of a person if Age is more than an equal to 18, Print "ADULT" otherwise Print "Minor".

b.

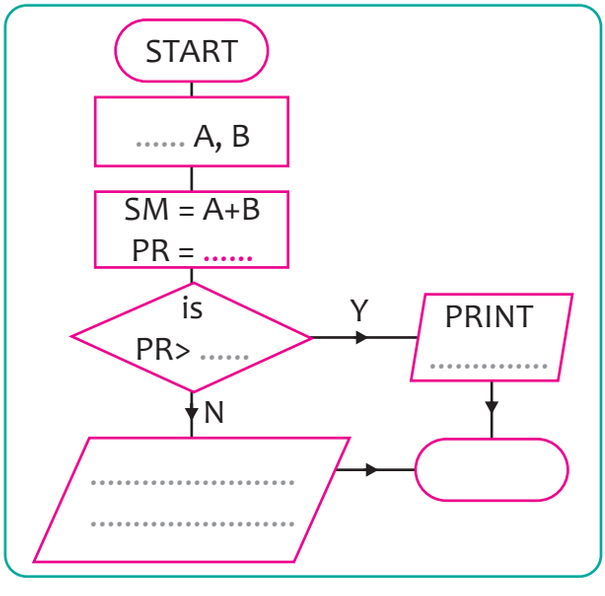

ACCEPT two numbers, if their product is more their Sum, Print "MORE" otherwise Print "LESS".